AQA

Please write clearly in block capitals.

Centre number | | | | | | Candidate number | | | | |

Surname _____

Forename(s) _____

Candidate signature _____
I declare this is my own work.

A-level
PSYCHOLOGY

Paper 2 Psychology in context

Thursday 25 May 2023 Afternoon Time allowed: 2 hours

Materials
For this paper you may use:
- a calculator.

Instructions
- Use black ink or black ball-point pen.
- Fill in the boxes at the top of this page.
- Answer **all** questions.
- You must answer the questions in the spaces provided. Do **not** write outside the box around each page or on blank pages.
- If you need extra space for your answer(s), use the lined pages at the end of this book. Write the question number against your answer(s).
- Do all rough work in this book. Cross through any work you do not want to be marked.

Information
- The marks for questions are shown in brackets.
- The maximum mark for this paper is 96.
- Questions should be answered in continuous prose. You will be assessed on your ability to:
  – use good English
  – organise information clearly
  – use specialist vocabulary where appropriate.

For Examiner's Use	
Section	Mark
A	
B	
C	
TOTAL	

Do not write outside the box

Section A

Approaches in psychology

Answer **all** questions in this section.

Only **one** answer per question is allowed.

For each question completely fill in the circle alongside the appropriate answer.

CORRECT METHOD 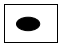

WRONG METHODS 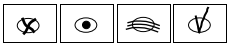

If you want to change your answer you must cross out your original answer as shown. 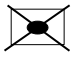

If you wish to return to an answer previously crossed out, ring the answer you now wish to select as shown. 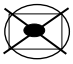

0 1 Which of the following statements is correct according to the psychodynamic approach?

Shade **one** circle only.

[1 mark]

A The ego is present at birth. ⬭

B The id is based on the morality principle. ⬭

C The id is part of the unconscious mind. ⬭

D The superego mediates between the demands of the id and ego. ⬭

0 2 State **one** assumption of the cognitive approach.

[1 mark]

_____

_____

Do not write outside the box

Steph and Georgie are both working mothers.

Steph enjoys being challenged at work. Steph's daughter listens to her mother's colleagues praising and admiring Steph's work and sees the awards she has been presented with in recognition of her effort. Steph's daughter is an enthusiastic student who is keen to be challenged at school.

Georgie hates her job. Her daughter has heard her boss shout at her down the phone for missing deadlines and sees how tired Georgie is after staying up late working. Georgie's daughter feels anxious when she is given difficult work and does not want to go to school.

0 3 How might vicarious reinforcement explain the different attitudes of Steph's and Georgie's daughters to their schoolwork?

[4 marks]

Extra space

Turn over for the next question

Do not write outside the box

0 4 Explain **one** strength **and one** limitation of using social learning theory to explain the different attitudes of Steph's and Georgie's daughters.

[6 marks]

0 5 In what ways might the biological approach explain the different attitudes of Steph's and Georgie's daughters to their schoolwork?

[4 marks]

Do not write outside the box

0 6 Outline and briefly discuss cognitive neuroscience.

[8 marks]

Do not write outside the box

Extra space

24

Do not write outside the box

Section B

Biopsychology

Answer **all** questions in this section.

Biological rhythms are influenced by endogenous pacemakers and exogenous zeitgebers.

0 7 Outline the difference between endogenous pacemakers and exogenous zeitgebers. Use examples in your answer.

[2 marks]

Xavier was cycling to school when he fell off his bike into the road. A teacher saw a car swerve, narrowly missing Xavier. The teacher checked Xavier was safe and asked him what had happened.

Xavier could hardly speak; his heart was pounding, and his mouth was dry. He felt sick and his hands were shaking. It took Xavier 20 minutes to feel calm again.

0 8 Outline the fight or flight response and use this to explain what Xavier was experiencing.

[6 marks]

Do not write outside the box

Extra space

Xavier was not wearing a helmet. The teacher told him how lucky he was not to have suffered brain damage. She told him about a man who had been cycling without a helmet. He had fallen off his bicycle and now found it difficult to produce speech.

Xavier laughed and said, "I am young. If I had an accident, my brain would just recover on its own and get me back to normal."

0 9 Discuss research into plasticity and functional recovery of the brain after trauma. Refer to the views of the teacher and Xavier in your answer.

[16 marks]

You may use this space to plan your answer.

Do not write outside the box

Do not write outside the box

Extra space

Do not write outside the box

24

Do not write outside the box

Section C

Research methods

Answer **all** questions in this section.

A psychologist wanted to investigate whether exercise would affect stress levels in 15-year-olds. Previous research into the effects of exercise on stress in teenagers had shown that exercise decreased stress levels.

The psychologist decided to use a repeated measures design to investigate the effects of exercise on stress levels in 20 15-year-old students. All the students were approaching their end-of-year exams.

For **Condition A**, students were required to complete a 2 km run during their morning breaktime each school day for one week.

In **Condition B**, students continued their normal activities in the playground during their morning breaktime each school day for one week.

At the end of each week of the investigation, for both **Condition A** and **Condition B**, each student was asked to rate their levels of stress on a rating scale of 1–10, where the higher the self-reported rating the greater the stress levels.

1 0 Which of the following types of hypothesis is **not** appropriate for the psychologist to use in their study?

Shade **one** circle only.

[1 mark]

A Directional hypothesis

B Non-directional hypothesis

C Null hypothesis

D One-tailed hypothesis

Do not write outside the box

1 1 Explain why a repeated measures design was more appropriate than an independent groups design in this study.

[2 marks]

To improve the validity of the findings, the psychologist counterbalanced the students across the experimental conditions.

1 2 Describe how the psychologist could have counterbalanced the students across the experimental conditions.

[3 marks]

Students self-reported their stress levels on a scale of 1–10.

1 3 Explain how this might have affected the validity of the data collected.

[4 marks]

Do not write outside the box

1 4 Explain **one** strength **and one** limitation of collecting quantitative data in this study.

[4 marks]

The psychologist calculated the median and range of stress ratings after each condition. This data is presented in **Table 1**.

Table 1 Median and range of stress ratings reported in each experimental condition

	Condition A (2 km breaktime run)	**Condition B (normal breaktime activities)**
Median stress levels	5	6.5
Range	6	3

1 5 What do the median and range values presented in **Table 1** suggest about the students' stress ratings after each condition? Justify your answer.

[4 marks]

Do not write outside the box

1 6 Explain **one** limitation of using the range to represent the spread of stress ratings.

[4 marks]

A Wilcoxon test was used to determine whether differences in stress ratings were significant. The psychologist used a 0.01 level of significance.

1 7 Explain what it would mean if the results in the above study were significant at the 0.01 level.

[2 marks]

The psychologist found that the difference was **not** significant at the 0.01 level.

The psychologist was concerned that there might have been a type II error.

1 8 Explain what is meant by a type II error in the context of this study.

[2 marks]

Do not write outside the box

1 9 Suggest **one** way the psychologist could reduce the chance of a type II error.

[1 mark]

Your psychology teacher has read about the beneficial effects of exercise.

She asks you to design a study to see if there is a correlation between time spent swimming and anxiety levels in A-level psychology students.

You need to select a sample of 20 participants using random or stratified sampling.

2 0 Explain how a sample of 20 participants could be selected for your study using either random or stratified sampling.

Outline **one** strength of the sampling method you have selected.

[4 marks]

Do not write outside the box

Your teacher tells you **not** to use self-report to measure anxiety levels and tells you to use a different way of measuring anxiety.

2 1 Suggest how you could measure the co-variables, time spent swimming and anxiety levels, for your study.

[4 marks]

Co-variable 1 _____

_____

_____

_____

Co-variable 2 _____

_____

_____

_____

2 2 Suggest an appropriate statistical test that could be used to analyse the data in your study and explain **two** reasons for your choice in the context of your study.

[5 marks]

_____

_____

_____

_____

_____

_____

_____

_____

_____

_____

Extra space _____

_____

_____

Do not write outside the box

2 3 Briefly explain **one** reason why research should be peer reviewed.

[2 marks]

2 4 Identify **two** ethical issues in the design and conduct of psychological research.
In **each** case, explain how the issue you have identified could be dealt with.

[6 marks]

Extra space

48

END OF QUESTIONS

Do not write outside the box

There are no questions printed on this page

DO NOT WRITE ON THIS PAGE
ANSWER IN THE SPACES PROVIDED

Do not write outside the box

Question number	Additional page, if required. Write the question numbers in the left-hand margin.

Do not write outside the box

Question number	**Additional page, if required.** **Write the question numbers in the left-hand margin.**

Do not write outside the box

Question number	**Additional page, if required.** **Write the question numbers in the left-hand margin.**

Do not write outside the box

Question number	**Additional page, if required.** **Write the question numbers in the left-hand margin.**

Do not write outside the box

There are no questions printed on this page

DO NOT WRITE ON THIS PAGE
ANSWER IN THE SPACES PROVIDED

Copyright information

For confidentiality purposes, all acknowledgements of third-party copyright material are published in a separate booklet. This booklet is published after each live examination series and is available for free download from www.aqa.org.uk.

Permission to reproduce all copyright material has been applied for. In some cases, efforts to contact copyright-holders may have been unsuccessful and AQA will be happy to rectify any omissions of acknowledgements. If you have any queries please contact the Copyright Team.

Copyright © 2023 AQA and its licensors. All rights reserved.